Phase-locked loops

This worksheet and all related files are licensed under the Creative Commons Attribution License, version 1.0. To view a copy of this license, visit http://creativecommons.org/licenses/by/1.0/, or send a letter to Creative Commons, 559 Nathan Abbott Way, Stanford, California 94305, USA. The terms and conditions of this license allow for free copying, distribution, and/or modification of all licensed works by the general public.

Resources and methods for learning about these subjects (list a few here, in preparation for your research):

Question 1

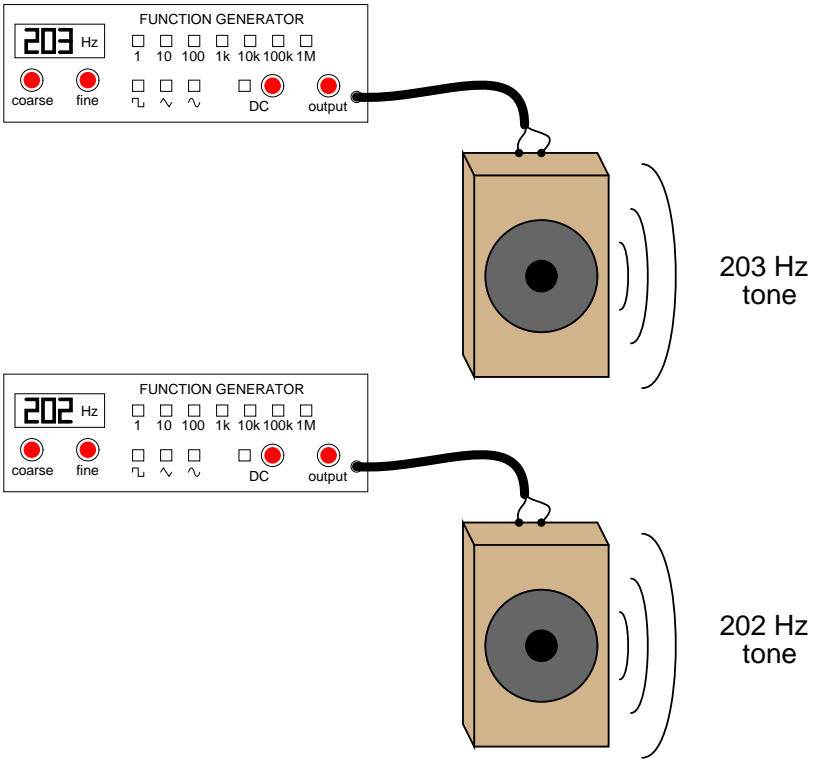

If you have ever heard the sound of a dual-engine airplane flying overhead, you probably noticed an unusual "beat" pattern to the engines' tone. The same phenomenon happens when you play the output of two audio signal generators through speakers, with the signal generators set to very similar (but not identical!) frequencies:

Explain how this phenomenon could be used by a technician to adjust two audio frequency sources to the same frequency, without the aid of any expensive test equipment such as a frequency counter or an oscilloscope.

file 01141

Question 2

What is a *VCO*?

file 01142

Question 3

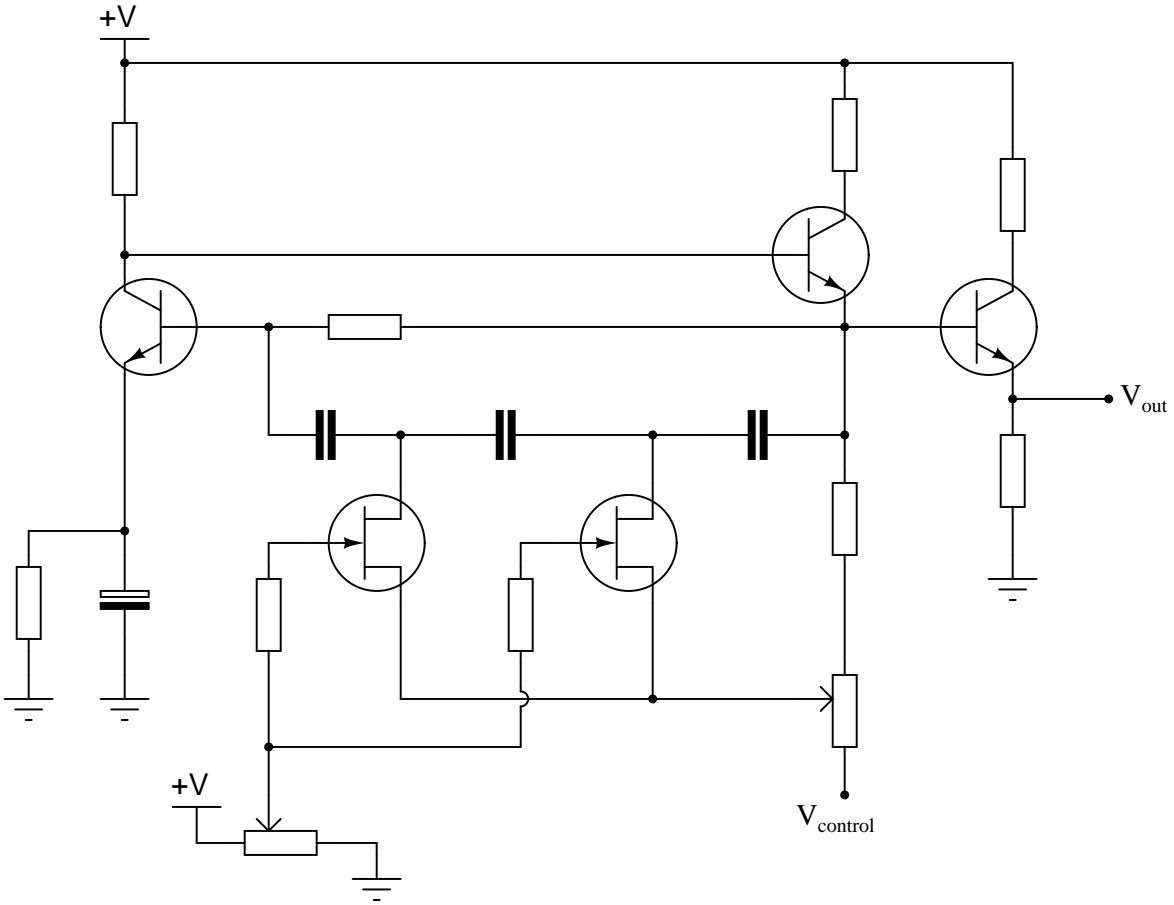

This is a schematic for a simple VCO:

The oscillator is of the RC "phase shift" design. Explain how this circuit works. Why does the output frequency vary as the control voltage varies? Does the output frequency increase or decrease as the control voltage input receives a more positive voltage?

Hint: the JFETs in this circuit are not functioning as amplifiers!

file 01187

Question 4

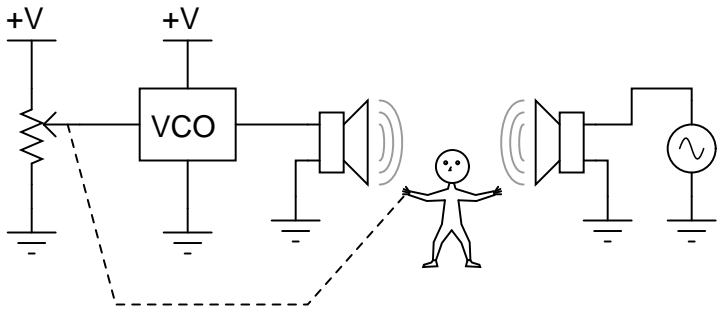

Suppose a technician connected a potentiometer to the input of a VCO, to act as a manually-variable voltage source. Then, the technician compares the output of the VCO with an external signal source that slowly changes frequency, adjusting the potentiometer to keep the two frequencies equal:

If a voltmeter were connected between the potentiometer wiper and ground, what would its indication represent (with regard to the external audio signal)?

Explain where *feedback* occurs in this system, and how the system may be automated so as to not require the continual attention of a technician.

file 01144

Question 5

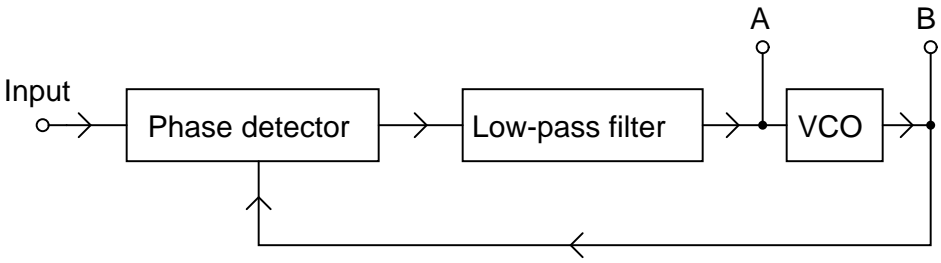

A block diagram of a *phase-locked loop* circuit looks like this:

Determine what type of electronic signals would be seen at points A and B for the following input conditions:

- Input = sine wave, steady frequency
- Input = sine wave, increasing frequency
- Input = sine wave, decreasing frequency
- Input = sine wave, frequency increases and decreases regularly

file 01143

Question 6

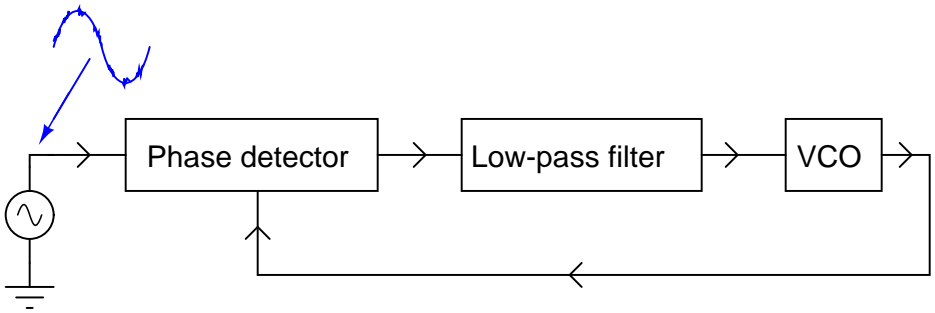

Suppose that a "noisy" AC signal of otherwise constant frequency is connected to the input of a phase-locked loop circuit:

Characterize the output waveform generated by the VCO. Will it be "noisy" as well? Why or why not?
file 01147

Question 7

Define the following terms, as they relate to phase-locked loop circuits:

- Center frequency
- Lock range
- Capture range
- Lock-up time

file 01146

Question 8

"FM" means "frequency modulation," and it refers to the encoding of a waveform by changing (modulating) the frequency of another. This is the technology used in broadcast FM radio transmission:

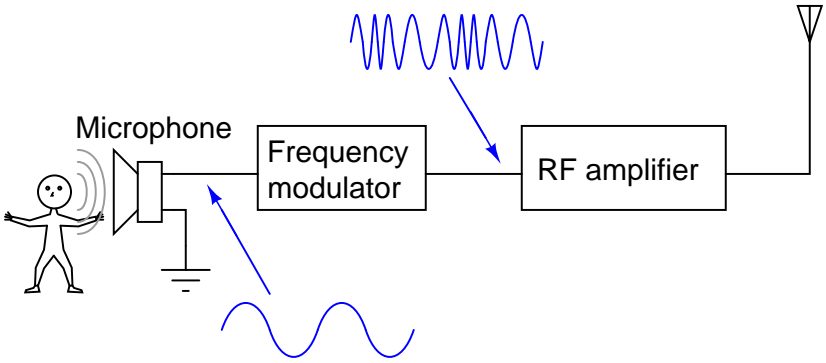

FM broadcast radio transmitter

This is how FM radio communication works: by modulating the frequency of a radio-frequency (RF) signal according to the amplitude of the voltage signal produced by a microphone.

Explain how a phase-locked loop circuit could be used to *"demodulate"* the output of an FM radio station, so as to extract the broadcaster's audio signal from the RF waveform.

file 01145

Answers

Answer 1

Adjust the frequency of one of the sources until no "beating" sound is heard anymore between the two audio tones.

Answer 2

A *VCO* is a Voltage Controlled Oscillator.

Answer 3

To understand how the JFETs are functioning in this VCO design, closely examine the "saturation" regions of a JFET's characteristic curves. Note that these regions appear as nearly straight-line sections. This indicates something about the behavior of a saturated JFET that is exploited in this VCO circuit.

The output frequency *decreases* as the control voltage becomes more positive.

Answer 4

The wiper voltage in this system is representative of the external signal's frequency. Feedback occurs in the "loop" formed by the technician's hand, adjusting the potentiometer in response to changes in differential frequency.

Answer 5

- Input = sine wave, steady frequency
  - **A**: Steady DC voltage
  - **B**: frequency equal to input signal

- Input = sine wave, increasing frequency
  - **A**: Increasing DC voltage
  - **B**: frequency equal to input signal

- Input = sine wave, decreasing frequency
  - **A**: Decreasing DC voltage
  - **B**: frequency equal to input signal

- Input = sine wave, frequency increases and decreases regularly
  - **A**: DC voltage that rises and falls with input frequency
  - **B**: frequency equal to input signal

Answer 6

The VCO's output waveform will not be noisy like the input waveform.

Answer 7

- Center frequency: the "free-running" frequency of a PLL's voltage-controlled oscillator.
- Lock range: the range of input signal frequencies that a PLL is able to remain "locked in" to.
- Capture range: the range of input signal frequencies that a PLL is able to lock in to, from an unlocked state.
- Lock-up time: the amount of time required for a PLL to "lock in" to a given input frequency, from a cold start.

Answer 8

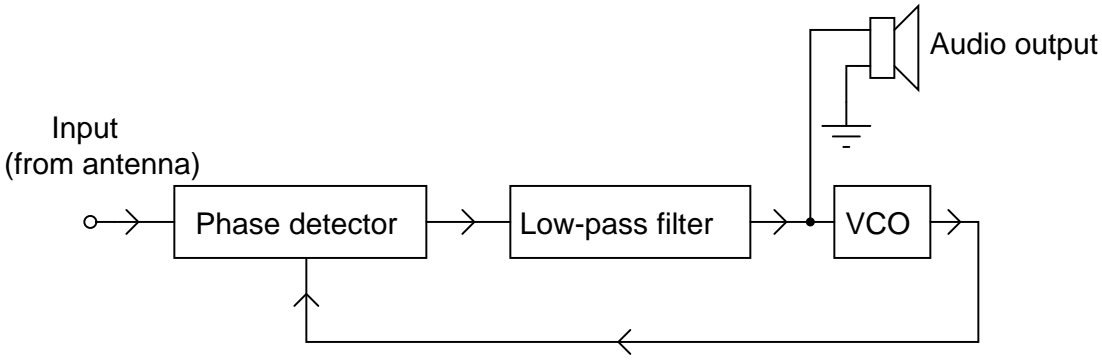

This diagram, of course, shows a much-simplified system for FM demodulation:

Notes

Notes 1

This is a very simple experiment to set up in the classroom, but beware! I once had two audio signal generators creating low-frequency sine-wave tones for my students, shortly after their lunch break. With full stomachs, a couple of my students had a very difficult time remaining awake while listening to the low tones.

Notes 2

Ask your students how a VCO might be used in a circuit. What, exactly, does "voltage controlled" mean?

Notes 3

Not only does this question allow students to examine the workings of a VCO, but it also provides a good review of JFET theory, as well as a practical example of a special application of junction field-effect transistors.

Note: the schematic diagram for this circuit was derived from one found on page 997 of John Markus' Guidebook of Electronic Circuits, first edition. Apparently, the design originated from a Motorola publication on using field effect transistors ("Low Frequency Applications of Field-Effect Transistors," AN-511, 1971).

Notes 4

Tell your students that voltage-controlled oscillators are sometimes called *voltage-to-frequency converters*. Then, ask them to explain how the presence of feedback in this system provides a *frequency-to-voltage conversion* function.

The question regarding automation of this system may be challenging for some of your students. If they cannot give a technical answer for this question, ask them to explain "in layman's terms" what the additional components must do. Accurately identifying the function of a human operator is the first step in designing an automation system!

Notes 5

The purpose of this question is to get students to recognize the function of each "block" in a phase-locked loop. Having them predict the types of output signals at points A and B for different input signal conditions reveals whether or not they understand the concept.

Ask them where they obtained their information on phase-locked loop operation. I've seen quite a few tutorials on the internet for this subject, so there should be no problem with students finding sources.

Notes 6

Ask your students how this behavior of the PLL circuit could be advantageous. What practical purpose(s) can students think of for a PLL, used as such?

Notes 7

Ask your students to explain which range – lock or capture – is narrower, and why.

Notes 8

Despite the crudeness of the answer given, the basic operational theory of a PLL demodulator should be apparent for students to see. Discuss the operation of this circuit with your students, making sure all of them comprehend the purpose of a PLL.